SUITABLE FOR KS1

HAYNES INTERNATIONAL MOTOR MUSEUM

COUNTING WITH CARS PART 2

How many cars have parked at the Museum? Count the cars in each box and circle the correct number.
Answer sheet on the back, don't peek!

4	6	3

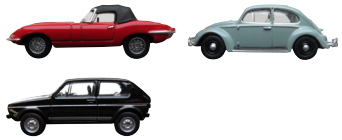

7	5	2

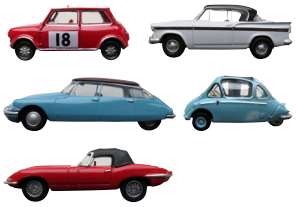

1	2	9

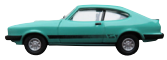

8	5	7

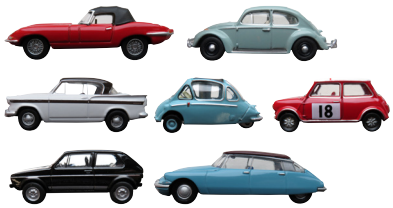

10	8	4

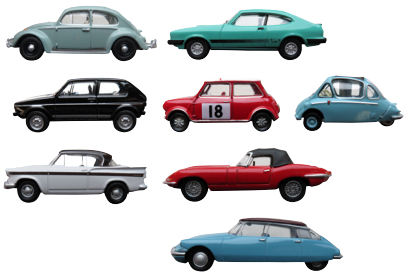

6	4	2

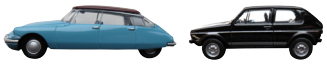

4	5	2

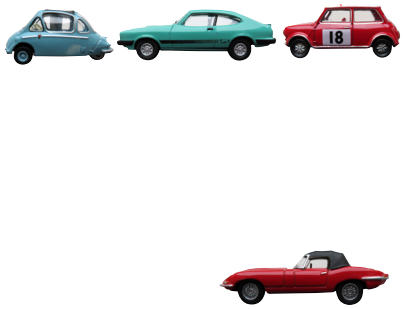

8	10	12

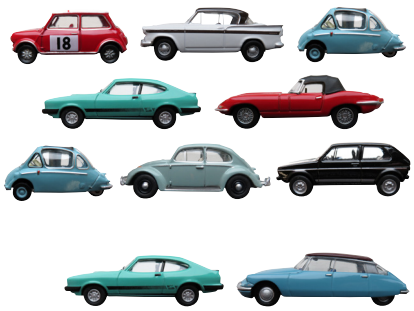

16	3	4

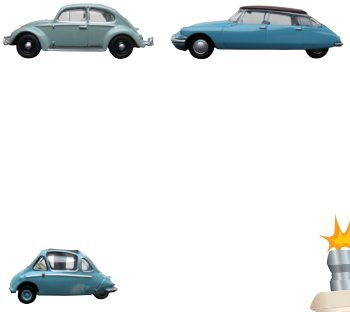

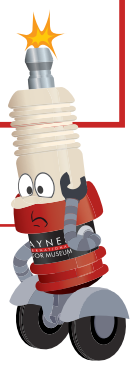

HOW DID YOU GET ON? Show us your fantastic maths skills

#HaynesAtHome #MuseumFromHome

NO PEEKING NOW!

Qu 1. 3

Qu 2. 5

Qu 3. 1

Qu 4. 7

Qu 5. 8

Qu 6. 2

Qu 7. 4

Qu 8. 10

Qu 9. 3